# Shape Scavenger Hunt: How Many 2D and 3D Shapes?

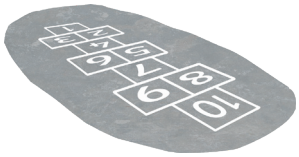

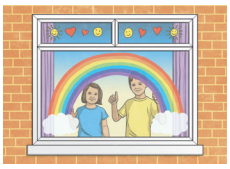

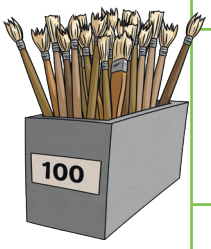

Explore your school environment. How many different 2D and 3D shapes can you find? Complete the tally chart to record how many times you find each shape.

| Shape | Tally | Total |
|---|---|---|
| square 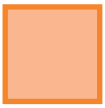 | | |
| rectangle 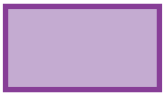 | | |
| circle 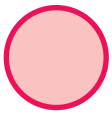 | | |
| triangle  | | |
| sphere 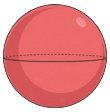 | | |
| cone 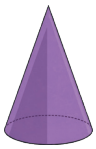 | | |
| cube 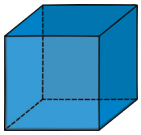 | | |
| cylinder 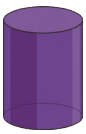 | | |

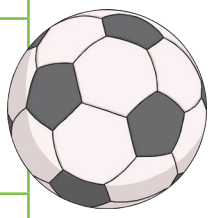

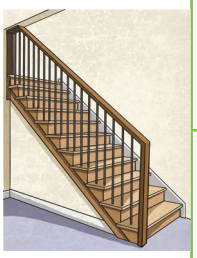

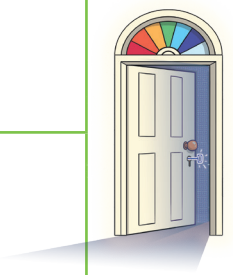



visit twinkl.com

# Shape Scavenger Hunt: How Many 2D and 3D Shapes?

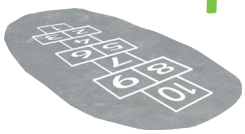

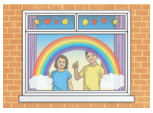

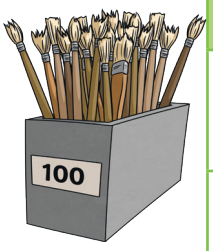

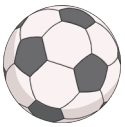

Explore your school environment. How many different 2D and 3D shapes can you find? Complete the tally chart to record how many times you find each shape.

| Shape | Tally | Total |
|---|---|---|
| square 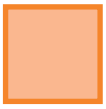 | | |
| rectangle 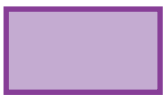 | | |
| circle 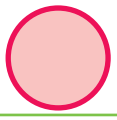 | | |
| triangle  | | |
| hexagon 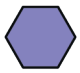 | | |
| pentagon 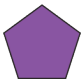 | | |
| cone 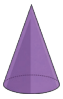 | | |
| cube 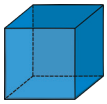 | | |
| cylinder 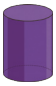 | | |
| cuboid 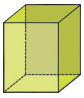 | | |
| sphere 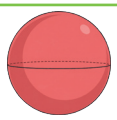 | | |
| square based pyramid 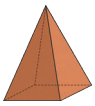 | | |

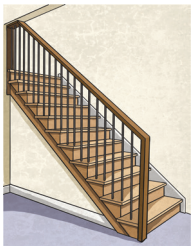

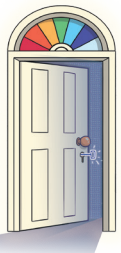

Which shape is found most frequently around your school? _____



visit twinkl.com

# Shape Scavenger Hunt: How Many 2D and 3D Shapes?

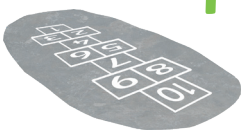

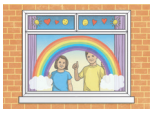

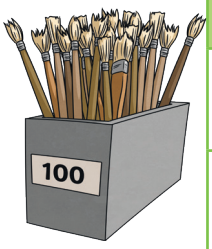

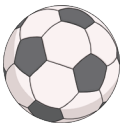

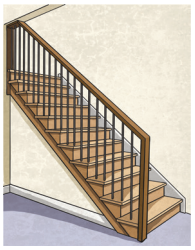

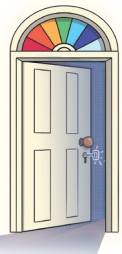

Explore your school environment. How many different 2D and 3D shapes can you find? Complete the tally chart to record how many times you find each shape.

| Shape | Tally | Total |
|---|---|---|
| square | | |
| rectangle | | |
| circle | | |
| triangle | | |
| hexagon | | |
| pentagon | | |
| octagon | | |
| cone | | |
| cube | | |
| cylinder | | |
| cuboid | | |
| sphere | | |
| square based pyramid | | |
| triangular prism | | |
| triangular based pyramid | | |

visit twinkl.com

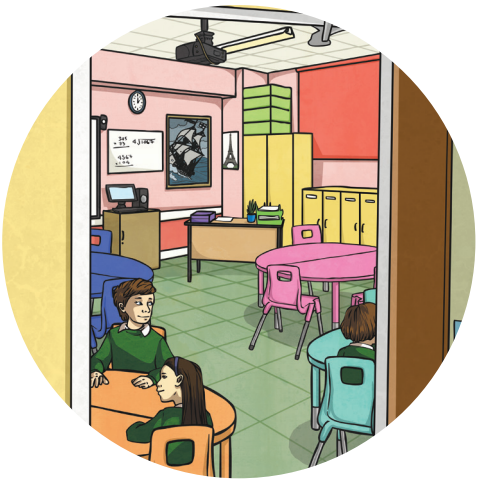

Which shape is found most frequently around your school?

_____

Why do you think this shape is used so frequently?

_____



visit twinkl.com