Making Doubles

1.

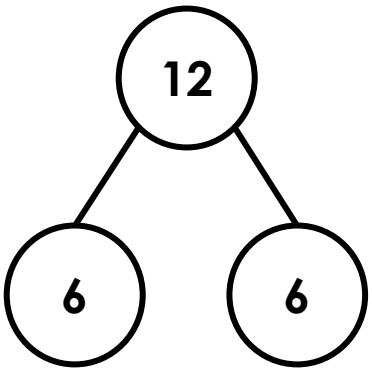

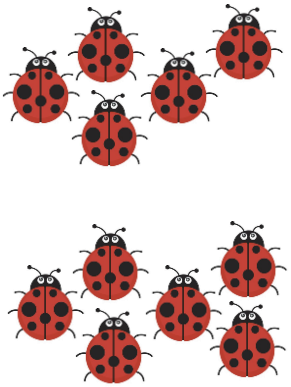

Circle the odd one out.

6 + 6 = 12

2. Complete the part-whole models below.

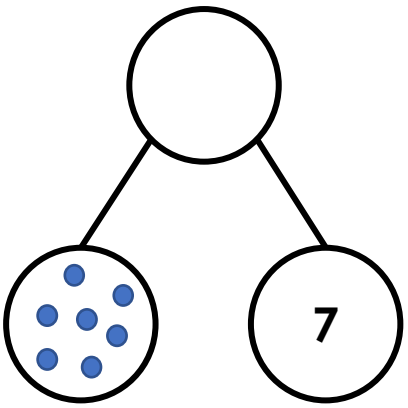

A.

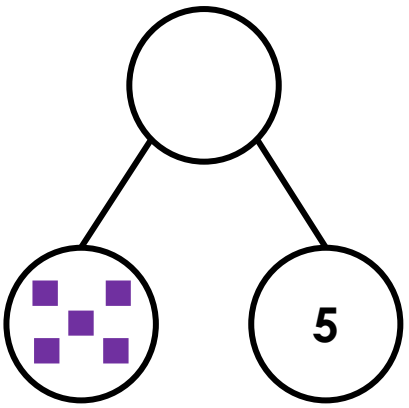

B.

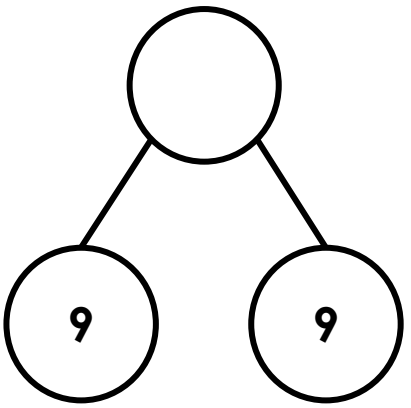

C.

3.

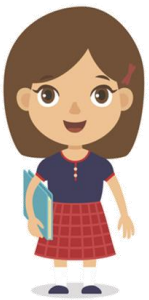

Tia thinks that all of the calculations below are correct. Is she right? Explain why.

Double 10 is 20

Double 6 is 14

Double 8 is 16

© Classroom Secrets Limited 2020

Visit kids.classroomsecrets.co.uk for online games to support learning.

Join our Group: Coronavirus Home Learning Support for Teachers and Parents